www.PapaCambridge.com

UNIVERSITY OF CAMBRIDGE INTERNATIONAL EXAMINATIONS
General Certificate of Education Advanced Subsidiary Level and Advanced Level

GEOGRAPHY **9696/22**

Paper 2 Advanced Physical Options **October/November 2011**

INSERT

1 hour 30 minutes

READ THESE INSTRUCTIONS FIRST

This Insert contains all the Figures and the Photograph referred to in the questions.

This document consists of **4** printed pages.

© UCLES 2011

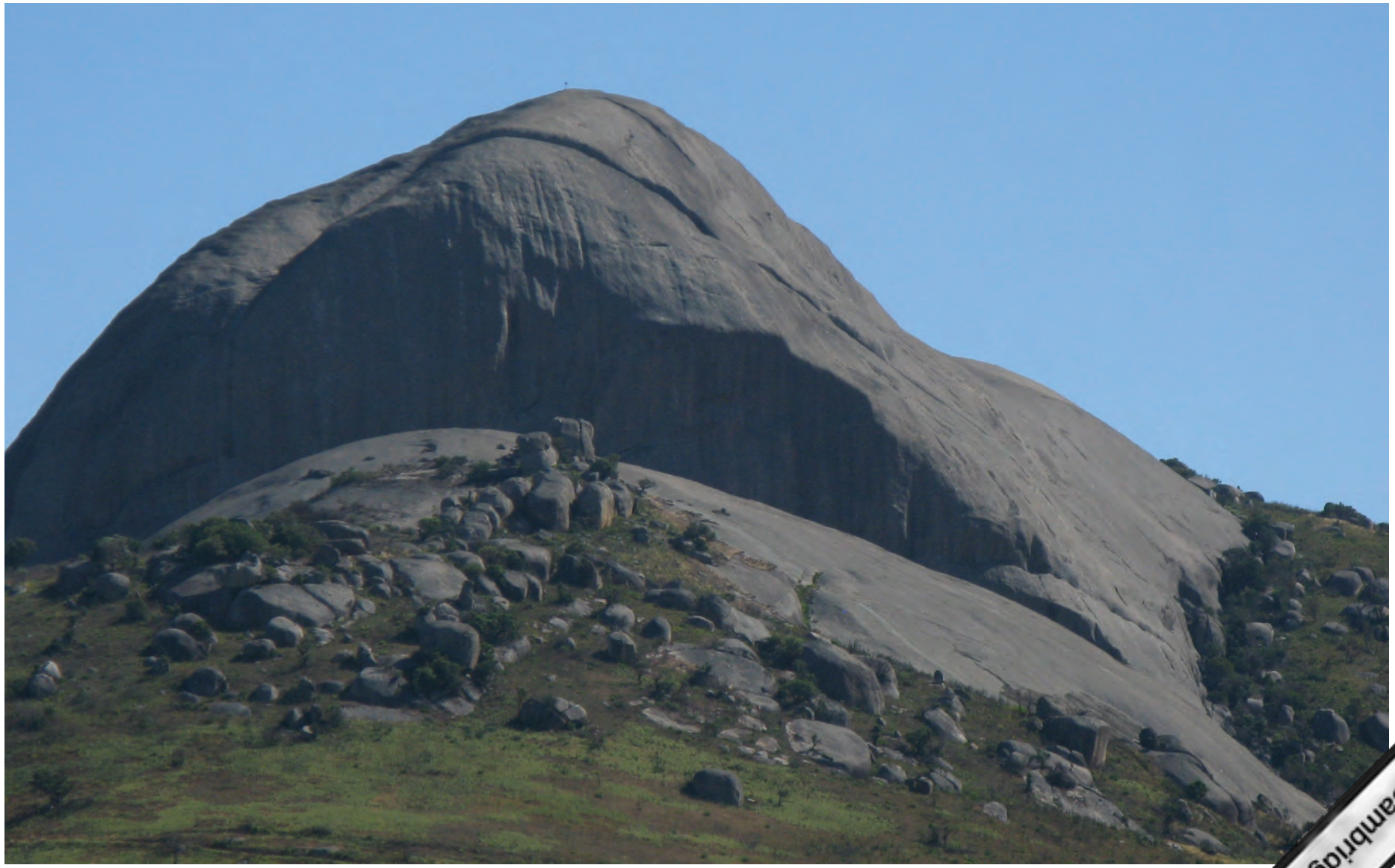

Photograph A for Question 1

A granite landform in South Africa

www.PapaCambridge.com

www.PapaCambridge.com

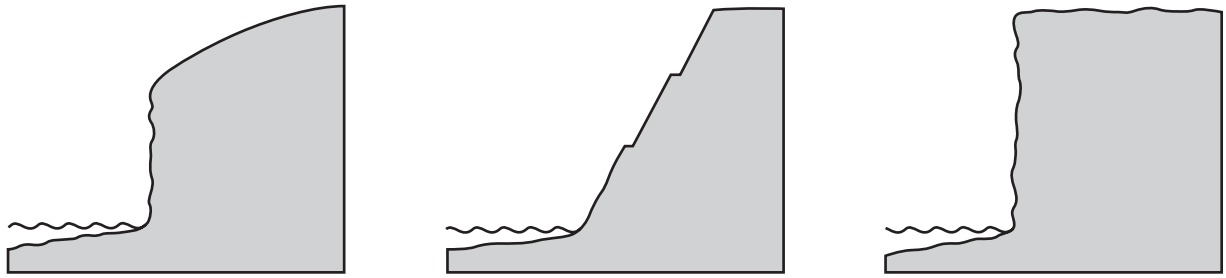

Fig. 1 for Question 3

Three types of cliff profile

profile A profile B profile C

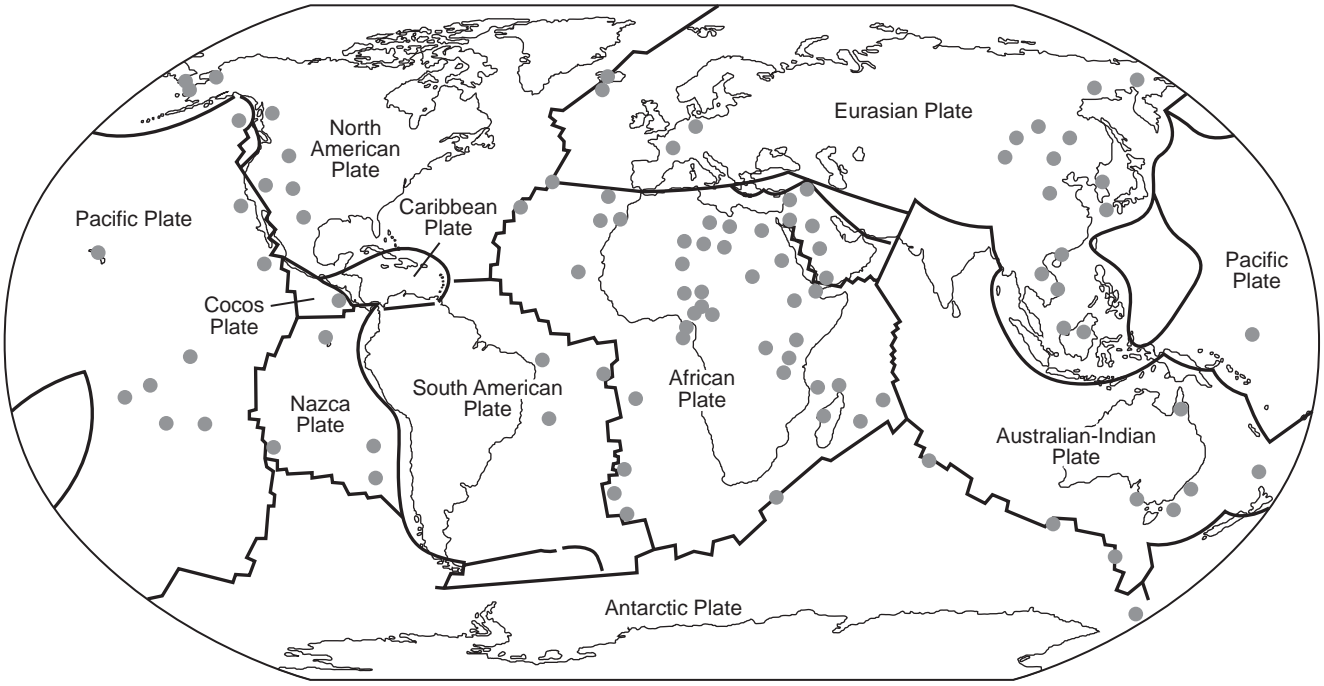

Fig. 2 for Question 5

Global distribution of volcanic hot spots

Key

plate boundaries

volcanic hot spot

www.PapaCambridge.com

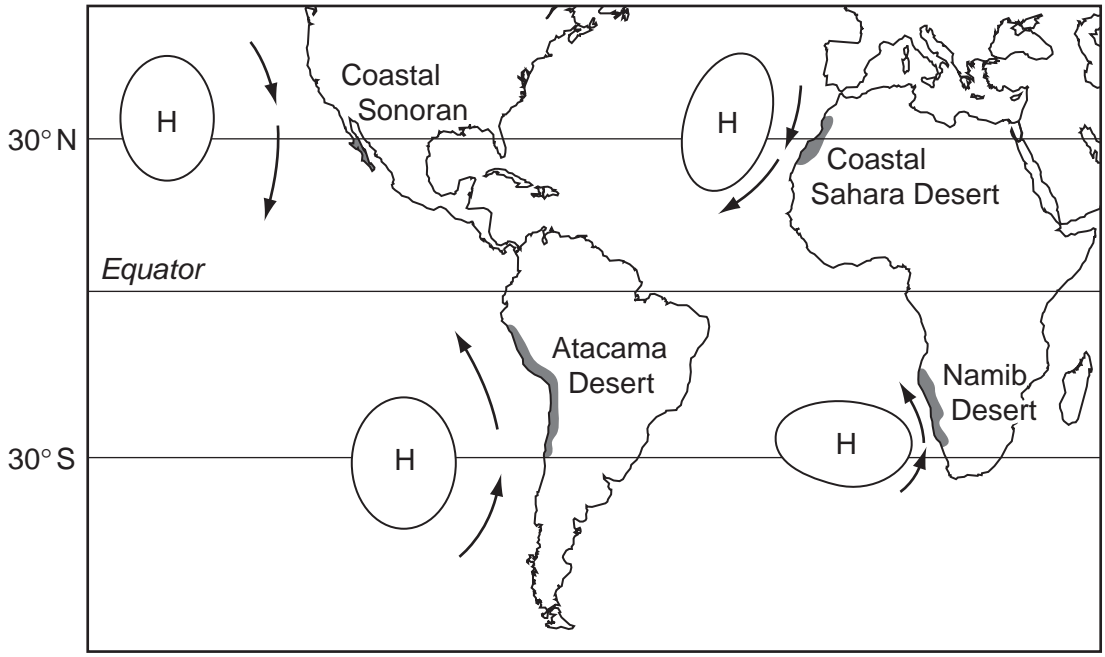

Fig. 3 for Question 7

Location of some coastal deserts

Permission to reproduce items where third-party owned material protected by copyright is included has been sought and cleared where possible. Every reasonable effort has been made by the publisher (UCLES) to trace copyright holders, but if any items requiring clearance have unwittingly been included, the publisher will be pleased to make amends at the earliest possible opportunity.

University of Cambridge International Examinations is part of the Cambridge Assessment Group. Cambridge Assessment is the brand name of University of